Prénom :……
Date :……..

LE RECTANGLE

1-

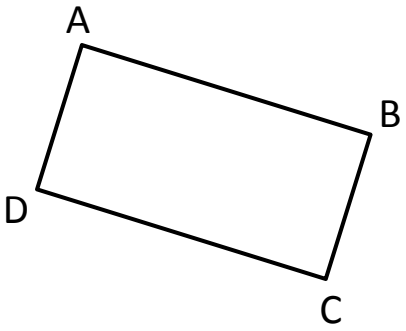

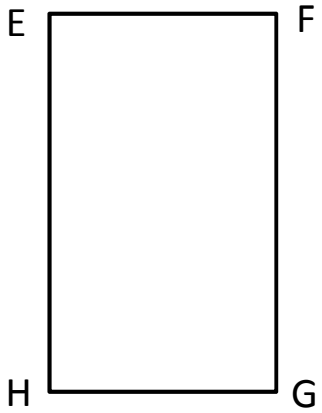

Mesure les côtés des rectangles. **Colorie** en rouge les angles droits.

AB = ...
BC = ...
CD = ...
DA = ...

EF = ...
FG = ...
GH = ...
HE = ...

2-

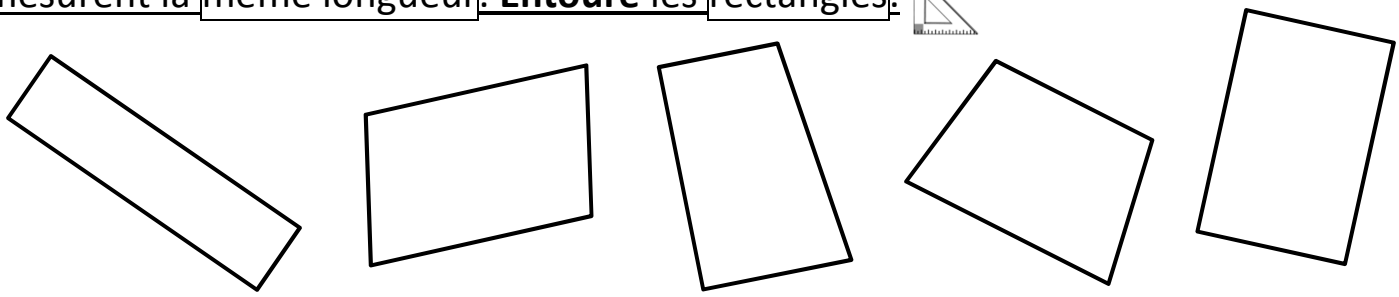

Colorie en rouge les angles droits. **Repasse** de la même couleur les côtés qui mesurent la même longueur. **Entoure** les rectangles.

3-

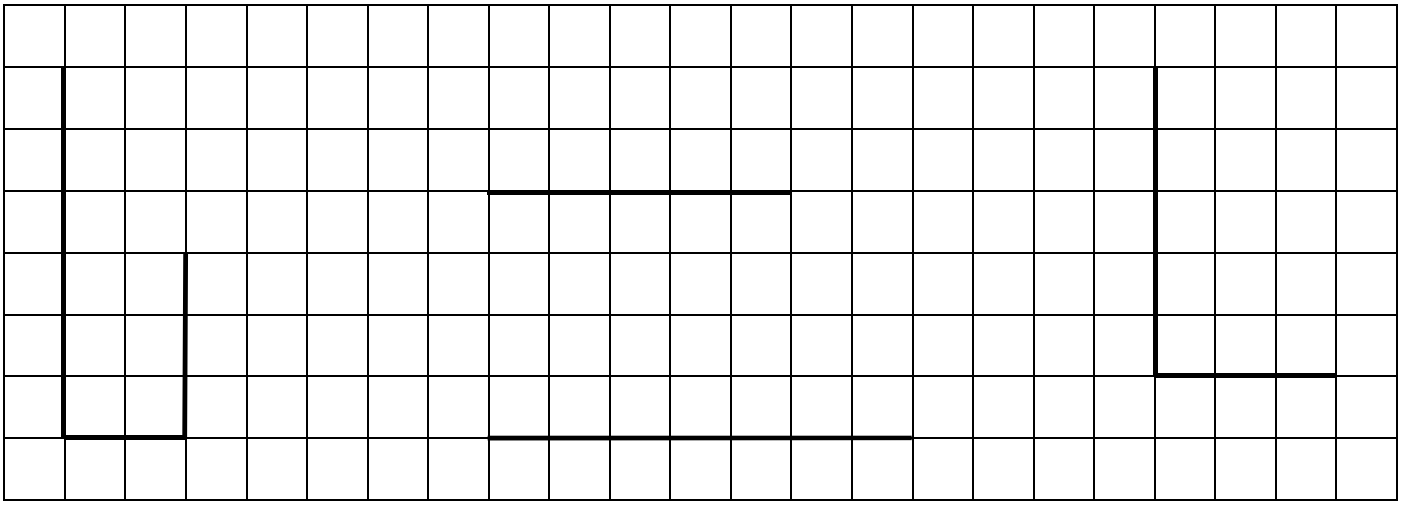

Finis de tracer les trois rectangles.

4-

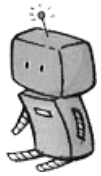

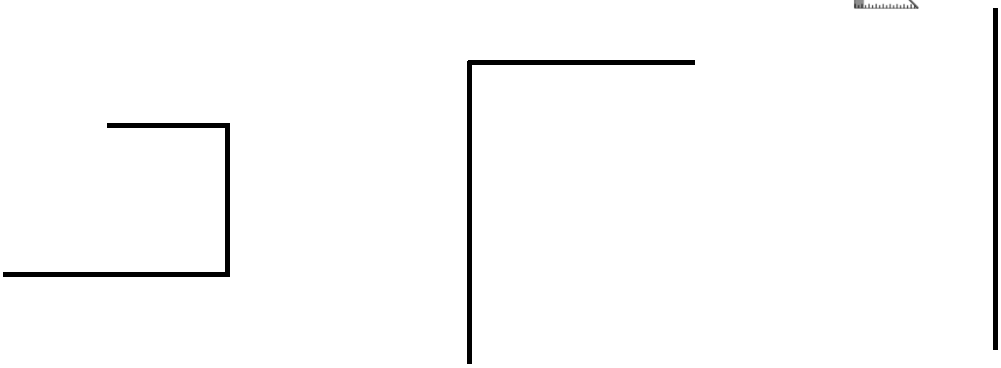

Finis de tracer les trois rectangles. **Utilise** l'équerre.